Name: ..... Date: .....

Complete the table below so that each way of expressing the time matches. An example is shown.

Analogue clock	Time in words	Digital
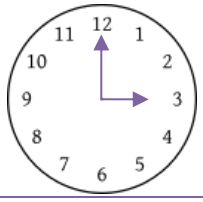	Three o'clock	3:00
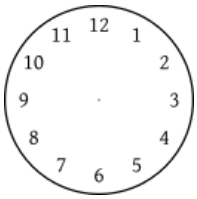		2:30
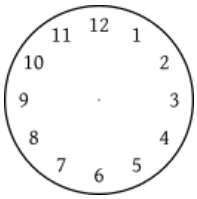		5:45
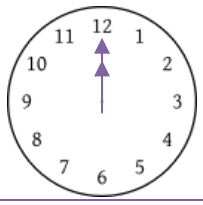		:
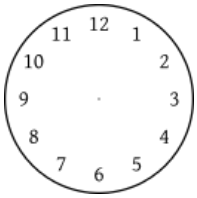	Half past seven	:
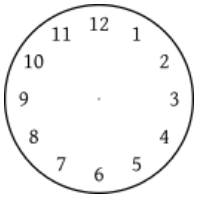		7:15
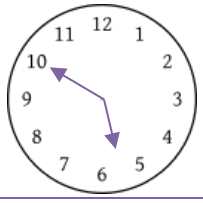		:
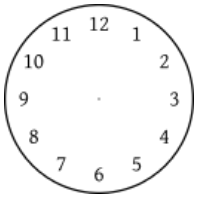	Quarter past 2	: