2D Shape Challenge

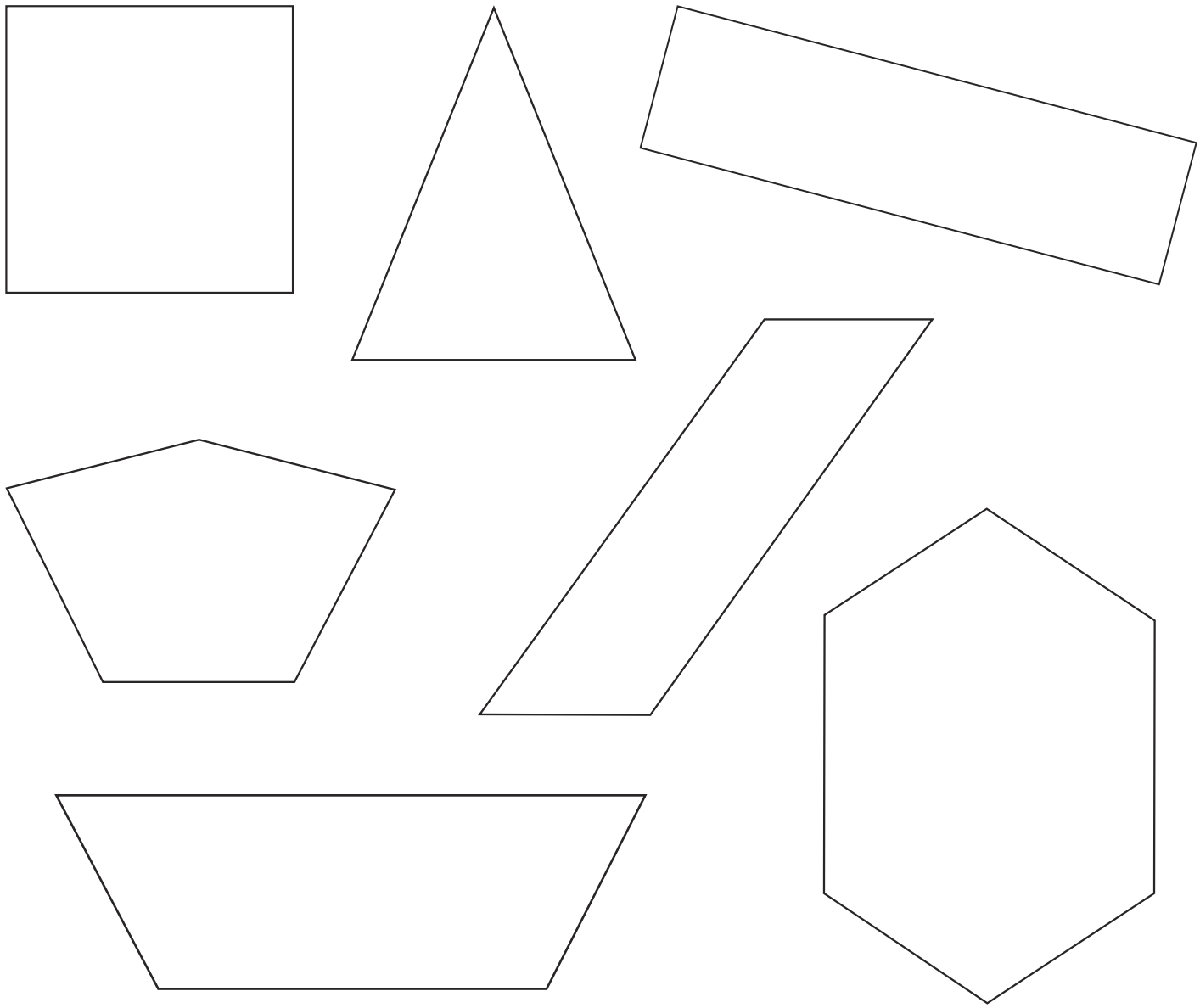

Use a ruler and protractor to measure and label the lengths and angles of these 2D shapes.

Choose one of the shapes and try drawing it yourself as accurately as you can.

2D Shape Challenge

Use a ruler and protractor to draw these shapes:

A 5cm square:

A 3.5cm x 4.5cm rectangle:

A 5cm equilateral triangle:

2D Shape Challenge

Use a ruler and protractor to draw these shapes:

A 3cm regular pentagon with interior angles 108°:

A 2.5cm regular hexagon with interior angles 120°:

A 1cm regular octagon with interior angles 135°: